Complete the .

a)

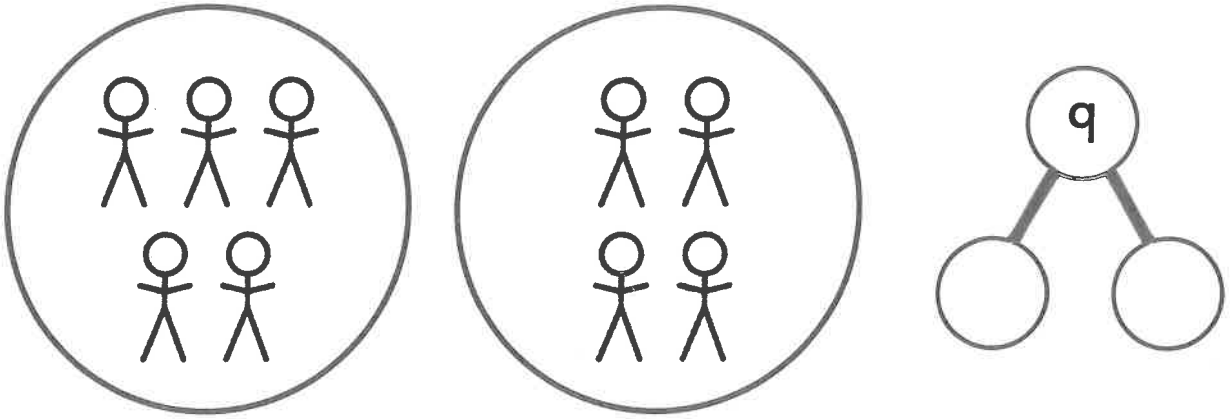

b)

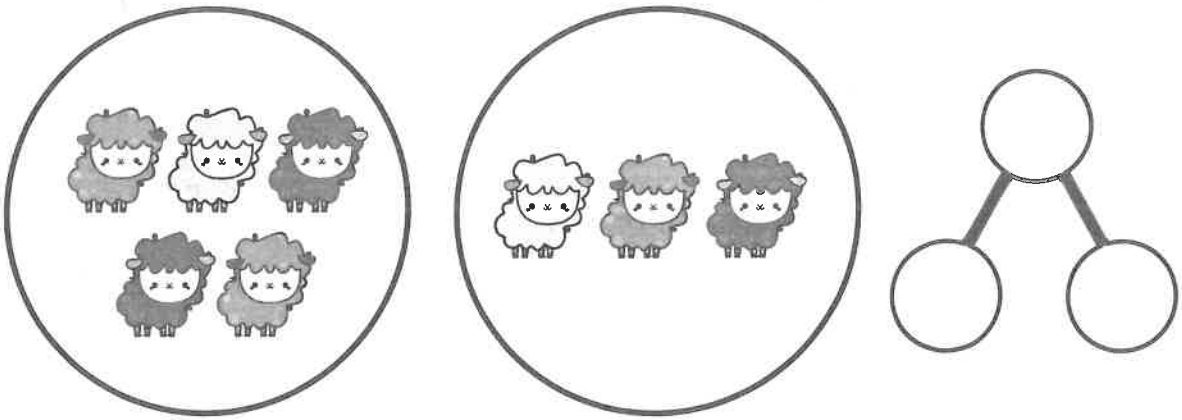

2 Draw in the circles to show the two groups.

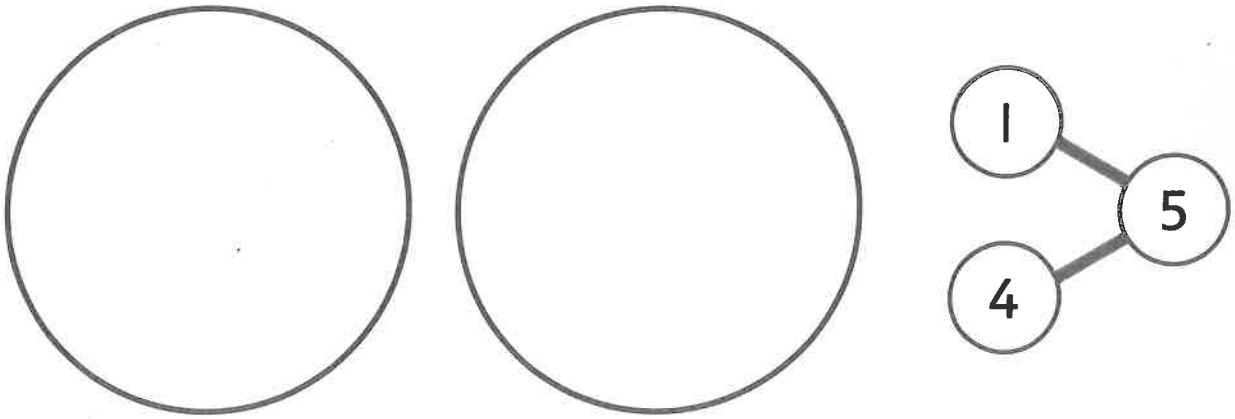

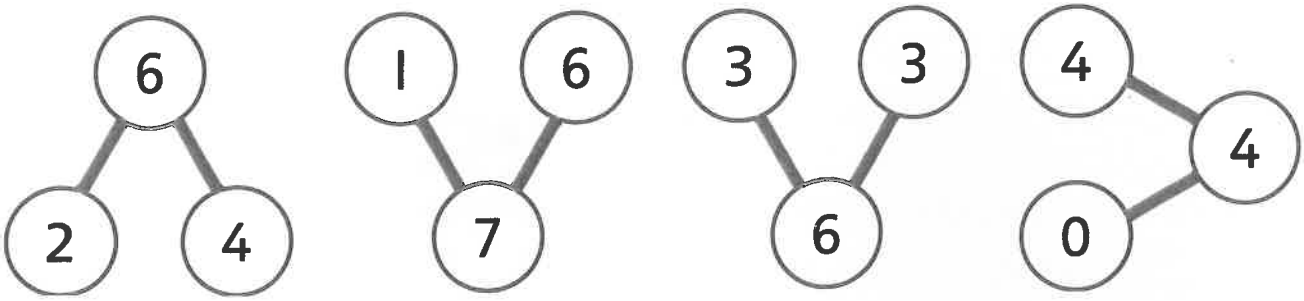

3 Match the number sentence to the .

3 + 3 = 6 4 + 0 = 4 6 = 2 + 4 7 = 1 + 6